Music 116–Assignment #1 Name:

Write out major scales starting on the specified tonic pitches in *treble clef* on the staves provided below. Remember to add the necessary accidentals.

B♭ major

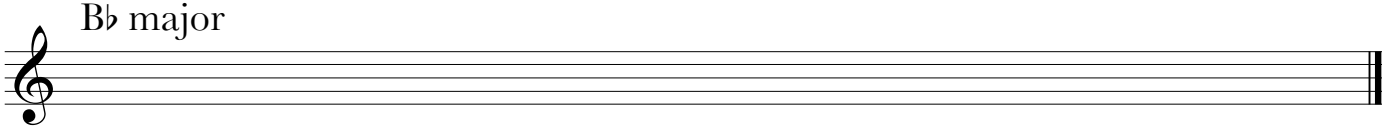

A major

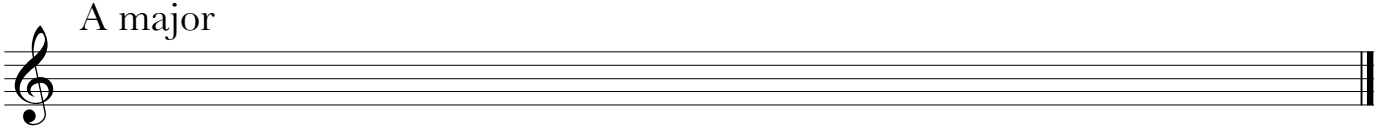

D♭ major

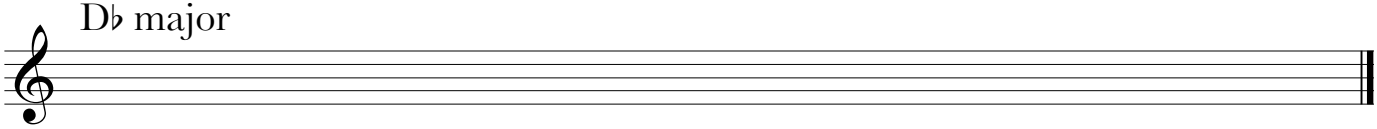

G major

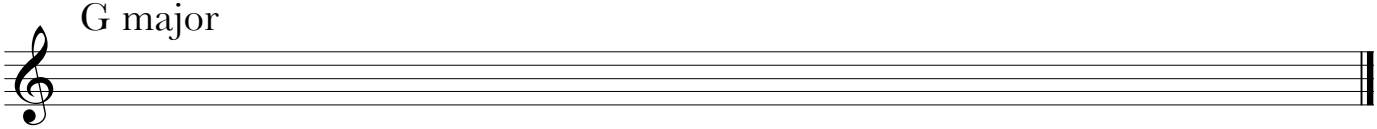

E♭ major

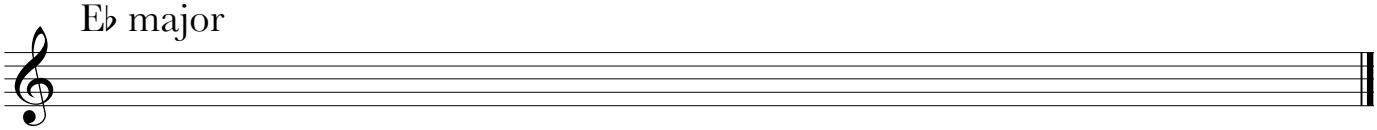

Write out major scales starting on the specified tonic pitches in *bass clef* on the staves provided below. Remember to add the necessary accidentals.

D major

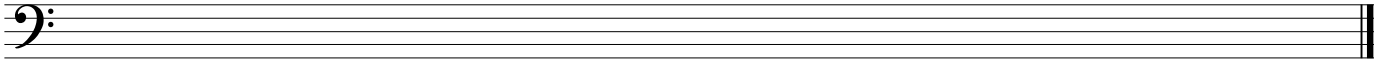

F♯ major

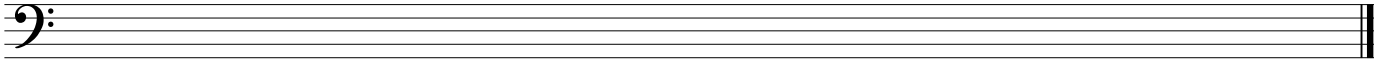

A♭ major

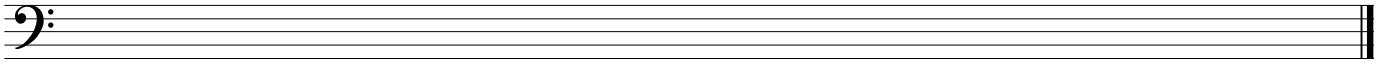

B major

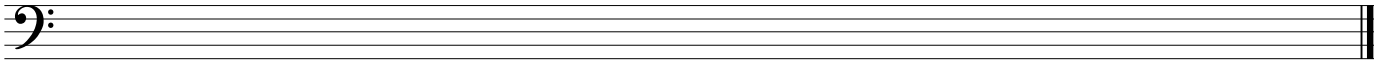

E major

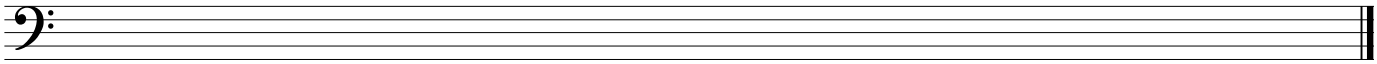